Draw and Compare Groundhog Shadows

Draw and Compare Shadows Name_____

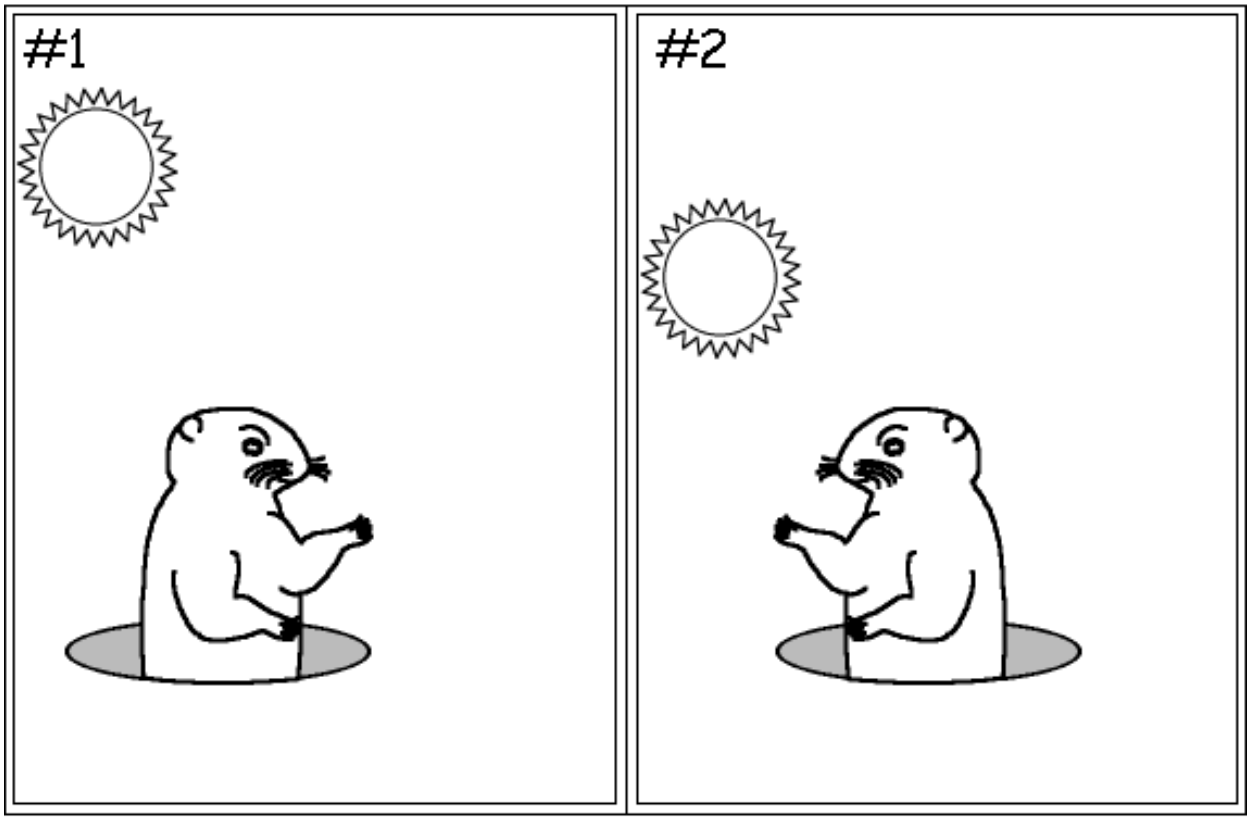

Draw this groundhog's shadow. Draw this groundhog's shadow.

Which groundhog is facing left? _____

Which one has its right paw up? _____

Which groundhog could see the sun? _____

Which one could see its shadow? _____

Which has a longer shadow? _____

@EnchantedLearning.com

Copyright © 2009-2025 EnchantedLearning.com

Draw and Compare Groundhog Shadows

Draw and Compare Shadows

Name Answer Key

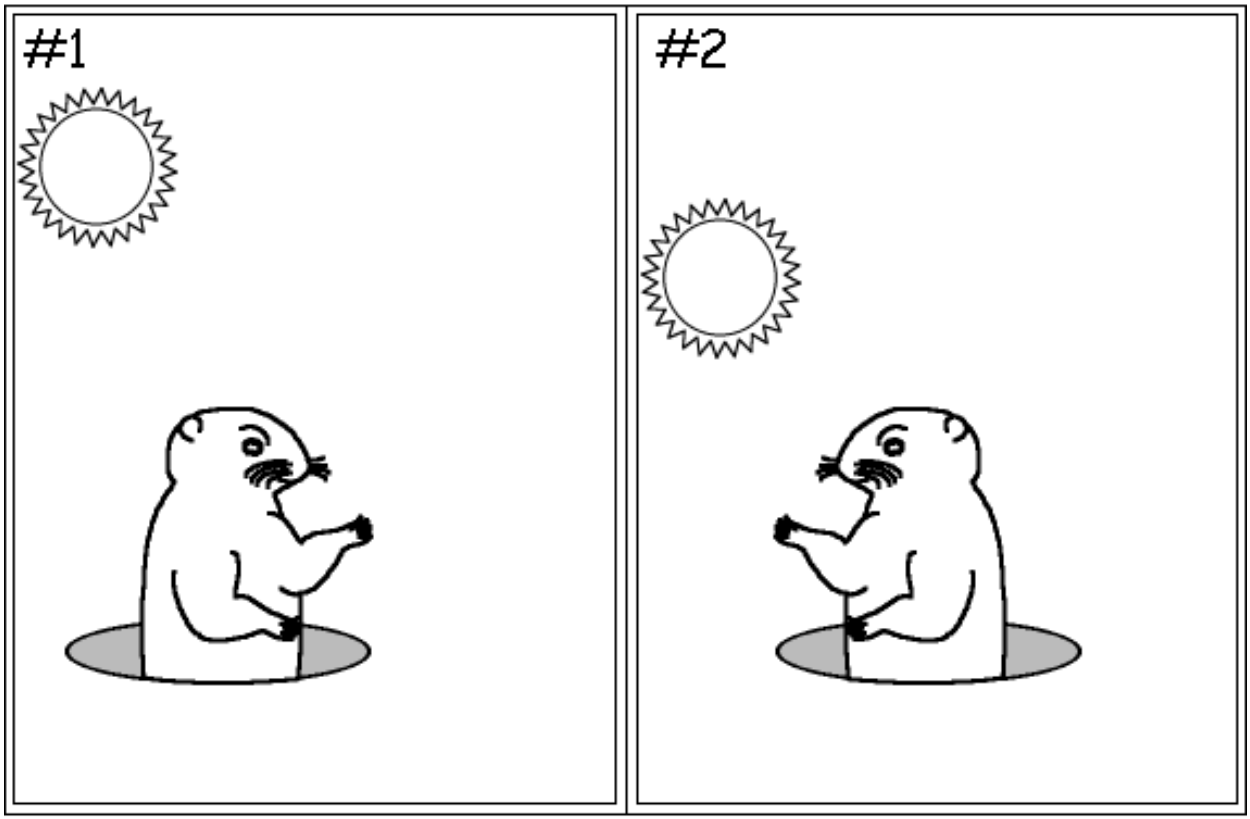

Draw this groundhog's shadow.

Draw this groundhog's shadow.

Which groundhog is facing left? 2

Which one has its right paw up? 2

Which groundhog could see the sun? 2

Which one could see its shadow? 1

Which has a longer shadow? 2

©EnchantedLearning.com

Copyright © 2009-2025 EnchantedLearning.com