Name: _____

Global Treasure Hunt #1

Use a globe or detailed world map to follow the trail.

1.

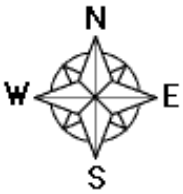

Find the longitude and latitude of where you are right now.

_____ , _____

2. Travel south to 90°S. What continent are you on?

A ___ ___ ___ ___ ___ ___ ___ ___ ___

3. Travel north along 75°W to the equator. What continent are you on?

___ ___ ___ ___ ___ ___ ___ ___ ___ ___ ___

4. Travel east along the equator to 20°E. What continent are you on?

___ ___ ___ ___ ___ ___

5. Go north on 20°E to 52°N. What continent are you on?

___ ___ ___ ___ ___ ___

6. Travel west along 52°N to 60°W. What continent are you on?

___ ___ ___ ___ ___ ___ ___ ___ ___ ___ ___ ___

7. Go north along 60°W to 90°N, then (still traveling in a straight line) travel south along 120°E to 50°N . What continent are you on?

___ ___ ___ ___

8. Continue traveling south for another 80°. What continent are you on?

___ ___ ___ ___ ___ ___ ___ ___ ___

9. You have just traveled to each of the seven _____ on earth.

___ ___ ___ ___ ___ ___ ___ ___ ___ ___

©EnchantedLearning.com

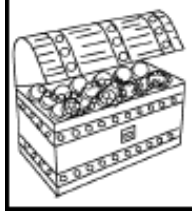

Write the circled letters: _ _ _ _ _ _ _ _ _ _

Unscramble the letters to find the geography word: _ _ _ _ _ _ _ _ _ _

Copyright © 2011-2025 EnchantedLearning.com

Name: ANSWER KEY

Global Treasure Hunt #1

Use a globe or detailed world map to follow the trail.

Answers

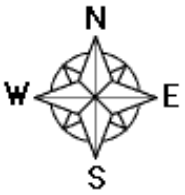

1. Find the longitude and latitude of where you are right now.

_____ , _____

2. Travel south to 90°S. What continent are you on?

A n t a r c t i c a

3. Travel north along 75°W to the equator. What continent are you on?

S o u t h A m e r i c a

4. Travel east along the equator to 20°E. What continent are you on?

A f r i c a

5. Go north on 20°E to 52°N. What continent are you on?

E u r o p e

6. Travel west along 52°N to 60°W. What continent are you on?

N o r t h A m e r i c a

7. Go north along 60°W to 90°N, then (still traveling in a straight line) travel south along 120°E to 50°N . What continent are you on?

A s i a

8. Continue traveling south for another 80°. What continent are you on?

A u s t r a l i a

9. You have just traveled to each of the seven _____ on earth.

c o n t i n e n t s

©EnchantedLearning.com

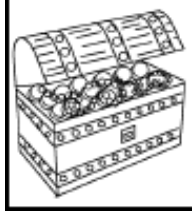

Write the circled letters: n t e c o n i t n s

Unscramble the letters to find the geography word: c o n t i n e n t s

Copyright © 2011-2025 EnchantedLearning.com